FOR OFFICIAL USE

| | | | | | |
|---|---|---|---|---|---|
| | | | | | |

# N5

National Qualifications 2023 MODIFIED

Mark

**X816/75/01** **Computing Science**

THURSDAY, 25 MAY

12:30 PM – 2:00 PM

*X816750 1*

**Fill in these boxes and read what is printed below.**

Full name of centre

Town

Forename(s)

Surname

Number of seat

Date of birth

Day Month Year

Scottish candidate number

**Total marks — 80**

**SECTION 1 — Software design and development, and Computer systems — 55 marks**

Attempt ALL questions.

**Attempt EITHER Section 2 OR Section 3**

**SECTION 2 — Database design and development — 25 marks**

**SECTION 3 — Web design and development — 25 marks**

**You may use a calculator.**

Show all workings.

Write your answers clearly in the spaces provided in this booklet. Additional space for answers is provided at the end of this booklet. If you use this space you must clearly identify the question number you are attempting.

Use **blue** or **black** ink.

Before leaving the examination room you must give this booklet to the Invigilator; if you do not, you may lose all the marks for this paper.

SQA ©

*X816750101*

Downloaded free from https://sqa.my/

MARKS | DO NOT WRITE IN THIS MARGIN

## SECTION 1 — SOFTWARE DESIGN AND DEVELOPMENT, AND COMPUTER SYSTEMS — 55 marks

**Attempt ALL questions**

**1.**

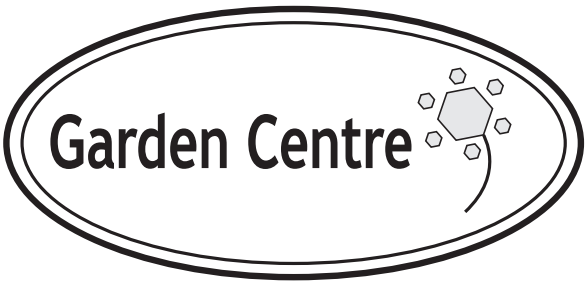

The logo below is stored as a vector graphic.

A polygon is one object used in this logo.

(a) State two attributes of this object. **2**

Attribute 1 _____

Attribute 2 _____

(b) State the name of one other object used in this logo. **1**

_____

**2.** An email has been intercepted by a hacker whilst being sent across a network. Part of the contents of the email are shown below.

A!e% #e 7y zX$s _£

Describe what has been done to the email to avoid it being understood by the hacker. **1**

_____

MARKS | DO NOT WRITE IN THIS MARGIN

**3.** A school wants to reduce the energy consumption of the computing department.

Pupils are already encouraged to put the computers into standby mode when not in use.

Describe two other methods to reduce the energy consumption of the computers. **2**

Method 1 _____

_____

Method 2 _____

_____

**4.**

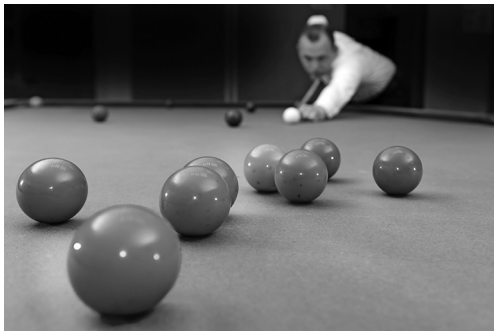

Snooker uses seven different coloured balls, each worth a different number of points.

| Colour of ball | Points |
|---|---|
| Red | 1 |
| Yellow | 2 |
| Green | 3 |
| Brown | 4 |
| Blue | 5 |
| Pink | 6 |
| Black | 7 |

A program has been written to record the number of points scored as each ball is potted.

State one example of extreme and exceptional test data that can be used for the input of points. **2**

Extreme _____

Exceptional _____

**[Turn over**

MARKS | DO NOT WRITE IN THIS MARGIN

**5.**

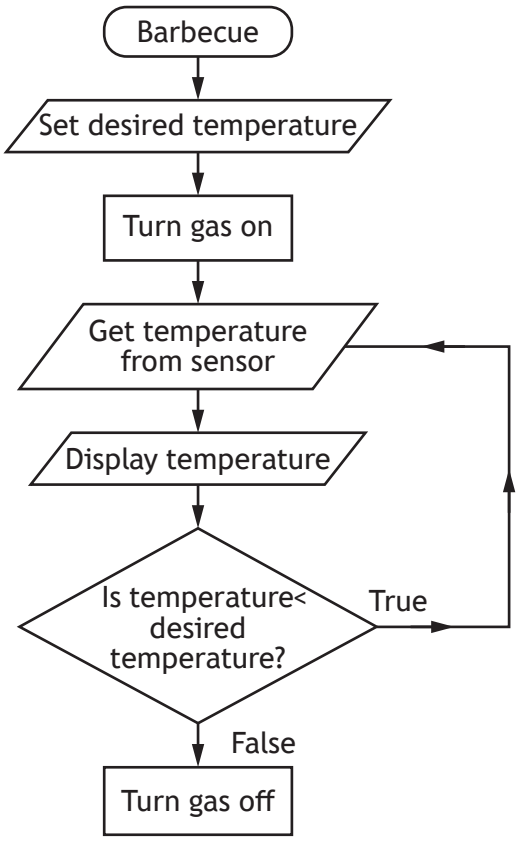

A program is being designed to control the gas burner on a barbecue.

State the design technique shown above. **1**

_____

MARKS | DO NOT WRITE IN THIS MARGIN

**6.**

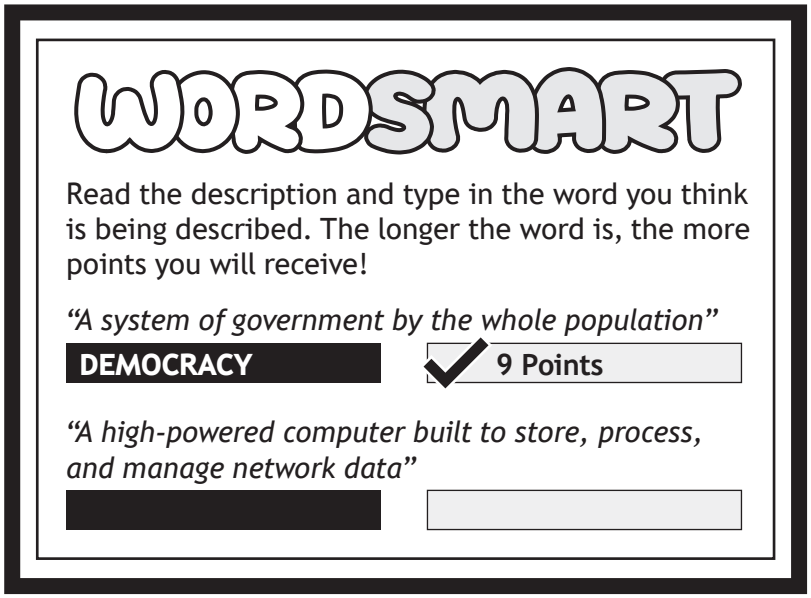

WordSmart is a computer game where players are shown a definition of a word and are asked to enter the word being described.

(a) A player enters the answer:

SERVER

(i) State how many bits would be required to store the player's answer using extended ASCII code. **1**

(ii) State the part of the processor used to temporarily store the answer. **1**

(b) If the correct word is entered, a point is awarded for each letter of the word as shown below.

| Word | Points |
|---|---|
| DEMOCRACY | 9 |
| SERVER | 6 |

State the predefined function used to count the number of characters in the player's correct answer. **1**

**7.**

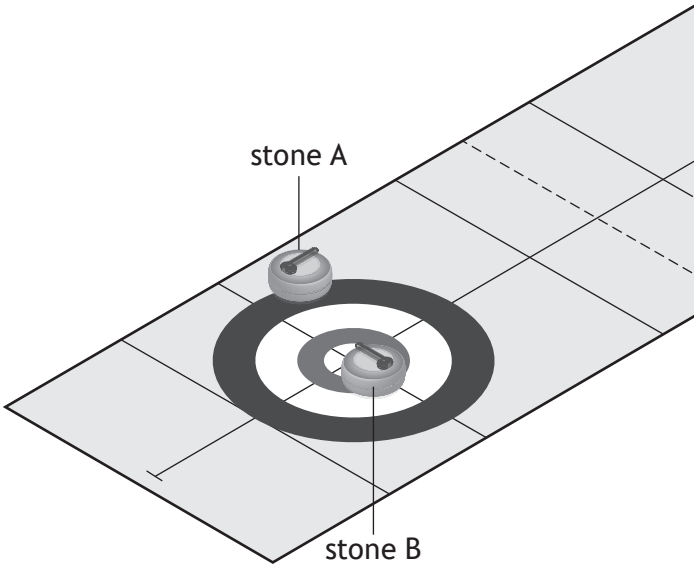

Curling is a sport where stones are thrown down a lane of ice towards a target. In the example below, stone B is closest to the middle of the target and is the winner.

A computer program calculates the distance of each stone from the middle of the target. The code below has been written to identify the winning stone but produces the wrong output.

```
...
Line 20   IF stone_A_distance < stone_B_distance THEN
Line 21     SEND "Stone B is the winner." TO DISPLAY
Line 22   ELSE
Line 23     SEND "Stone A is the winner." TO DISPLAY
Line 24   END IF
...
```

(a) State the type of error in the code above and how it can be corrected. **2**

Type of error _____

Correction _____

(b) State the part of the processor used to compare `stone_A_distance` to `stone_B_distance`. **1**

_____

MARKS | DO NOT WRITE IN THIS MARGIN

**8.** A window replacement company employs a programmer to write a program that calculates how much it will cost to fit triple glazed windows.

Small windows cost £299.99 and large windows cost £499.99 to replace.

The algorithm to calculate the cost is shown below.

1. Set totalCost to 0
2. Ask for number of rooms
3. Loop through the number of rooms
4. Ask for the number of small windows
5. Ask for the number of large windows
6. Calculate and update totalCost
7. End loop
8. Display totalCost

(a) Step 6 in the algorithm calculates and updates the total cost.

Using a programming language of your choice, write the code for step 6. **4**

**[Turn over**

**8. (continued)**

MARKS | DO NOT WRITE IN THIS MARGIN

(b) The total cost should be output as shown below.

| |
|---|
| The cost is £14999.50 for the windows |

Using a programming language of your choice and the variable name `totalCost`, write the code to produce the output above. **2**

(c) A hotel wants to replace 114 windows.

Convert this denary number to 8-bit binary. **1**

MARKS | DO NOT WRITE IN THIS MARGIN

**9.** A 9-hole golf course is introducing an app to replace paper scorecards. The total score is the number of times the player hits the ball to complete all 9 holes.

Below is an example of a paper scorecard that a player has filled in.

| Name: Sanya Abioye<br>Date: 25/5/2023 | |
|---|---|
| Hole | Score |
| 1 | 3 |
| 2 | 4 |
| 3 | 9 |
| 4 | 4 |
| 5 | 6 |
| 6 | 6 |
| 7 | 4 |
| 8 | 5 |
| 9 | 5 |
| **Total score** | 46 |

(a) Complete the analysis for the app by identifying the inputs and the output. **2**

| | |
|---|---|
| Inputs | |
| Process | Add up the scores |
| Output | |

**[Turn over**

**9. (continued)**

(b)

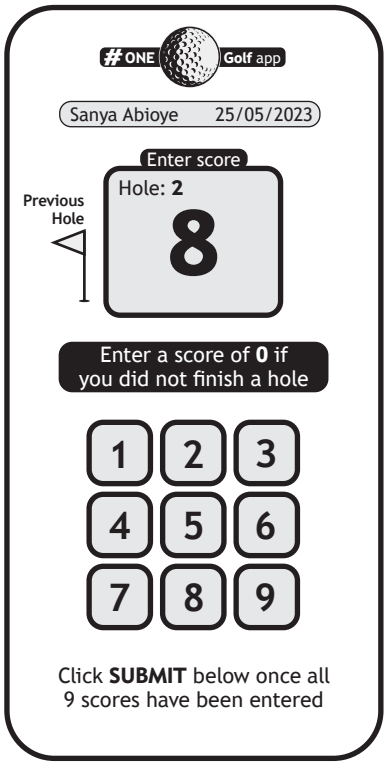

The following user interface is designed for the player to enter their score for each hole.

Give two reasons why this user interface design is not fit for purpose. **2**

Reason 1 _____

_____

Reason 2 _____

_____

**9. (continued)**

(c) Each hole has a target score known as the par value.

If a score entered is three or more above the par value for that hole it is adjusted to the par value plus two. This is shown below for holes 3 and 6.

| **Hole** | **1** | **2** | **3** | **4** | **5** | **6** | **7** | **8** | **9** | **Total Score** |
|---|---|---|---|---|---|---|---|---|---|---|
| Par | 3 | 4 | 4 | 4 | 4 | 3 | 4 | 4 | 5 | |
| Score | 3 | 4 | ~~9~~ | 4 | 6 | ~~6~~ | 4 | 5 | 5 | ~~46~~ |
| Final score | 3 | 4 | **6** | 4 | 6 | **5** | 4 | 5 | 5 | 42 |

Part of the code for the app is shown below.

```
...
Line 10   REPEAT 9 TIMES
Line 11     RECEIVE par FROM (INTEGER) KEYBOARD
Line 12     RECEIVE score FROM (INTEGER) KEYBOARD
Line 13     < calculate final score for each hole >
Line 14     < update totalScore >
Line 15   END REPEAT
Line 16   SEND totalScore TO DISPLAY
...
```

Using a programming language of your choice, write the code for line 13. **3**

(d) The final scores are stored within the app.

State the most suitable data structure and data type for storing the final score for each hole. **2**

Data structure _____

Data type _____

MARKS | DO NOT WRITE IN THIS MARGIN

**9. (continued)**

(e)

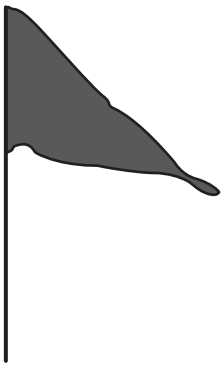

The app uses the following bit-mapped graphic.

Describe how a bit-mapped graphic is represented in a computer system's memory. **2**

MARKS | DO NOT WRITE IN THIS MARGIN

**10.** A communications company uses a program to calculate a customer's average data usage over a 12-month period.

An example of a customer's monthly data usage in gigabytes (GB) is shown below.

| ... | Feb | March | April | May | June | July | Aug | ... |
|---|---|---|---|---|---|---|---|---|
| | 50 | 41 | 30.8 | 35.7 | 32.7 | 23 | 19 | |

(a) The data usage for the customer in May is 35.7 GB. This value would be stored in a computer system using floating-point representation as shown below.

$$0.357 \times 10^2$$

Identify the mantissa and exponent in the above floating-point representation. **2**

Mantissa _____

Exponent _____

(b) The design below shows how a customer's average monthly data usage is calculated and displayed.

Algorithm

1. Store each month's data usage
2. Calculate the average monthly data usage
3. Display the average monthly data usage

The data structure `month` is used to store the data usage.

The variable `aveData` is used to store a customer's average monthly data usage.

Using a design technique of your choice, refine step 2. **4**

**10. (continued)**

(c) A customer's average monthly data usage is displayed using the following code.

```
SEND aveData TO DISPLAY
```

The above code displays the following value to a customer.

| 23.3123 |
|---|

Using a programming language of your choice, re-write this code so the customer's average monthly data usage will display as the following. **2**

| 23.3 |
|---|

(d) The following code checks if the customer receives both their mobile data and broadband from the company before offering them a discount.

```
...
Line 44   SET custDiscount TO 0.0
Line 45   < Repeat for each customer >
Line 46      IF mobileData = TRUE AND broadband = TRUE THEN
Line 47         SEND "You are due a 20% discount." TO DISPLAY
Line 48         SET cust Discount TO bill * 0.2
Line 49      END IF
Line 50   < End repeat>
...
```

(i) Identify the logical operator in the above code. **1**

_____

(ii) During translation the program stops and produces an error at line 48.

State the type of error that the programmer has made and how the error can be corrected. **2**

Type of error _____

Correction _____

**11.** Tarvit High School is trialling a voting system to decide their representative for the pupil council. A programmer creates a voting app to allow pupils to cast their vote. The winner is displayed once voting is closed.

**2023 Tarvit High School Pupil Council Representative Online Vote**

**A** Jade Hendry
**B** Lisa Murphy
**C** Lukasz Kowalski
**D** Robert Green

**Enter your vote using your keyboard: A, B, C or D** **C**

**2023 Tarvit High School Pupil Council Representative Current Votes**

| | |
|---|---|
| Jade Hendry | **22** |
| Lisa Murphy | **13** |
| Lukasz Kowalski | **19** |
| Robert Green | **21** |

(a) Identify one process carried out by the voting app. **1**

_____

_____

(b) A pupil must enter A, B, C or D to cast their vote.

(i) State the most suitable data type for storing the vote. **1**

_____

(ii) Using a design technique of your choice, design a solution that will allow only these values to be entered. **4**

MARKS | DO NOT WRITE IN THIS MARGIN

**11. (continued)**

(c) The following code displays the number of votes for each candidate.

```
...
Line 22   REPEAT 4 TIMES
Line 23     < display candidate name and number of votes >
Line 24   END REPEAT
...
```

Before the code is run it must be translated.

Complete the table below to identify the type of translator that should be used for each effect. **2**

| Type of translator | Effect |
|---|---|
| | Loop will be translated once and converted into machine code |
| | Loop will be translated four times as the program is run |

(d) After voting is closed three candidates have received the same number of votes. Their names are stored in a data structure called `winners`.

The app uses a predefined function to pick one candidate from `winners`.

Using a programming language of your choice, write the code that will display the name of the winning candidate. **3**

**[END OF SECTION 1]**

MARKS | DO NOT WRITE IN THIS MARGIN

## SECTION 2 — DATABASE DESIGN AND DEVELOPMENT — 25 marks

**Attempt ALL questions**

**12.** A database table stores data about balloon orders.

| Order | | | | | |
|---|---|---|---|---|---|
| **orderID** | **type** | **personalise** | **price** | **colour** | **collection** |
| NS254 | Number | No | 5.29 | Silver | 11/09/2023 |
| SM892 | Star | Yes | 3.99 | Red | 25/08/2023 |
| CM762 | Circle | Yes | 2.99 | Red | 25/08/2023 |
| CM766 | Circle | Yes | 4.99 | Blue | 05/06/2023 |
| NG982 | No1 Friend | No | 3.49 | Gold | 01/08/2023 |
| NB118 | No1 Teacher | No | 3.49 | Blue | 20/06/2023 |

(a) Balloons are available in a limited number of colours.
State the type of validation that should be implemented to achieve this. **1**

_____

(b) State the attribute type required for the following attributes. **2**

| Attribute | Attribute Type |
|---|---|
| personalise | |
| collection | |

**[Turn over**

MARKS | DO NOT WRITE IN THIS MARGIN

**13.** The sorted output below was produced by running a query in a database.

| contractCode | contractLength | phoneType | storage |
|---|---|---|---|
| IP24128 | 24 months | iPhone14 | 128 GB |
| IP18128 | 18 months | iPhone14 | 128 GB |
| GA18128 | 18 months | Galaxy S22 | 128 GB |
| GA24256 | 24 months | Galaxy Z | 256 GB |
| PI18256 | 18 months | Pixel 6a | 256 GB |
| IP18256 | 18 months | iPhone 14 | 256 GB |
| XP12256 | 12 months | Xperia 5 | 256 GB |
| IP24512 | 24 months | iPhone 14 | 512 GB |
| GA24512 | 18 months | Galaxy Z | 512 GB |

Complete the SQL statement used to produce this sorted output. **2**

```
SELECT contractCode, contractLength, phoneType, storage
FROM contract

ORDER BY _____
```

**14.** A window cleaning company wishes to create a database to store information about staff and the houses they clean. The company provides examples of information they would like to include.

House
houseID: DAL7233
Customer Name: Jacob Brown
Address: 8 Wishaw Place
Direct debit: No
Windows: 8
Cost: 15

Staff
staffID: 6290
Staff Name: Noah Canavan
Contact Telephone: 07387259004
Hours Per Week: 25

(a)

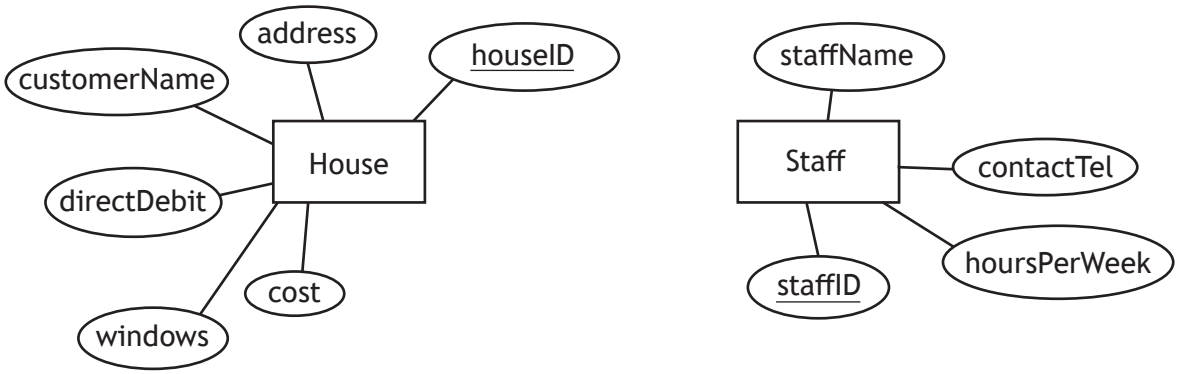

Each staff member is allocated a number of houses to clean. They clean the windows of the same houses each month.

Use the information provided to complete the entity relationship diagram below by:

- adding the missing key attribute
- drawing the relationship between the entities
- naming the relationship between the entities. **4**

**[Turn over**

**14. (continued)**

MARKS | DO NOT WRITE IN THIS MARGIN

(b) The relational database is implemented. Sample data from both tables is shown below.

| House | | | | | | |
|---|---|---|---|---|---|---|
| **houseID** | **customerName** | **address** | **directDebit** | **windows** | **cost** | **staffID** |
| BON4523 | Claire Banks | 168 Ferry Place | Yes | 6 | 13 | 1613 |
| DAL8001 | Stephen Jones | 7F Millbank | No | 3 | 7 | 1752 |
| EDI3189 | Ian Collins | 15 Robin Ave | Yes | 8 | 12 | 1613 |
| ... | ... | ... | ... | ... | ... | ... |

| Staff | | | |
|---|---|---|---|
| **staffID** | **staffName** | **contactTel** | **hoursPerWeek** |
| 2160 | Daniel Buchan | 07721454187 | 35 |
| 1613 | Jessie Tait | 07378565190 | 15 |
| 1752 | Nick Haig | 07745176623 | 27.5 |
| 1617 | Dagmara Dyner | 07178251143 | 35 |
| ... | ... | ... | ... |

(i) The database is used to identify all customer names and addresses that have 5 or more windows and are allocated to staff member Fatima Khan.

Complete the SQL statement below that would produce this output. **5**

```
SELECT _____

FROM _____

WHERE _____

_____

_____
```

(ii) The owner at 15 Robin Avenue has moved house. The new owner's name is Sue Horaz. They will still pay via direct debit.

Complete the SQL statement below to update this record. **1**

```
UPDATE House

SET _____

WHERE houseID = "EDI3189" ;
```

*X816750120*

MARKS | DO NOT WRITE IN THIS MARGIN

**14. (continued)**

(c) The following details are to be added into the `House` table.

| houseID | customerName | address | directDebit | windows | cost | staffID |
|---|---|---|---|---|---|---|
| BON9070 | Tia Neil | 77B Park Close | No | 5 | 9 | 3630 |

When attempting to add this data, the following error message is displayed.

**Error - referential integrity!**

The relationship does not allow this record to be inserted.

Explain the reason for this. **1**

_____

_____

_____

**[Turn over**

DO NOT WRITE IN THIS MARGIN

**15.** Bright Stars organise and run classes for children. Classes are organised into blocks, each running for 8 weeks.

The table `Class` stores data about the classes available.

The table `Booking` stores data about the children and their parents/guardians.

Sample data from each table is shown below.

**Class**

| classID | leaderName | day | time | location | sessionBlock | classAge |
|---|---|---|---|---|---|---|
| S1-141 | Suzanne | Mon | 10:45 | Grange | Summer | 1-2 Years |
| S2-228 | Claire | Tue | 11:50 | Lothianburn | Autumn | 3-4 Years |
| S2-871 | Jo | Mon | 13:00 | Gorebridge | Spring | 3-4 Years |
| B1-121 | David | Thur | 15:30 | Biggar | Winter | Babies |
| S1-333 | Alexander | Wed | 13:00 | Coldingham | Summer | 1-2 Years |
| S2-519 | Claire | Fri | 10:45 | Lothianburn | Autumn | 3-4 Years |
| B3-435 | Jose | Wed | 09:30 | Gorebridge | Spring | Babies |
| ... | ... | ... | ... | ... | ... | ... |

**Booking**

| bookingID | parentName | email | childName | childDOB | paid | classID |
|---|---|---|---|---|---|---|
| EF220731 | Esme Faulds | EFaulds22@mail.com | Quinn | 25/09/2022 | No | S1-333 |
| TR238270 | Tim Roberts | TRoberts2@mail.com | Lucas | 05/02/2023 | Yes | B1-121 |
| ZA200836 | Zoe Archer | ArcherLTD@mail.com | Blake | 11/01/2020 | Yes | S2-288 |
| FY229853 | Fen Yang | FYang131@mail.com | Freya | 06/06/2022 | No | S1-333 |
| ... | ... | ... | ... | ... | ... | ... |

*X816750122*

MARKS | DO NOT WRITE IN THIS MARGIN

**15. (continued)**

(a) Spring classes for babies are ending soon. An email needs to be sent to all parents to offer them a place in the Summer classes.

Design a query that could be used to generate a list of names and email addresses of parents with a child who attends a Spring class for babies. **4**

| | |
|---|---|
| Field(s) | |
| Table(s) | |
| Search Criteria | |

(b) A new class is going to be added for Autumn which will be run by Adam. This is added by executing the following SQL statement.

```
INSERT INTO Class (classID, leaderName, day, time,
location, sessionBlock, classAge)
VALUES ("B1-497", "Adam", "Mon", 15:30, "Grange","Autumn",
"Babies");
```

Tim Roberts, who made booking TR238270, would like to book their child Lucas onto this new class. He has not yet paid for the class.

Write an SQL statement that will add this booking to the `Booking` table, using the bookingID TR653726. **2**

**[Turn over**

**15. (continued)** **MARKS** DO NOT WRITE IN THIS MARGIN

(c) Some data needs to be removed from this table.

| Class | | | | | | |
|---|---|---|---|---|---|---|
| **classID** | **leaderName** | **day** | **time** | **location** | **sessionBlock** | **classAge** |
| S1-141 | Suzanne | Mon | 10:45 | Grange | Summer | 1-2 Years |
| S2-228 | Claire | Tue | 11:50 | Lothianburn | Autumn | 3-4 Years |
| S2-871 | Jo | Mon | 13:00 | Gorebridge | Spring | 3-4 Years |
| B1-121 | David | Thur | 15:30 | Biggar | Winter | Babies |
| S1-333 | Alexander | Wed | 13:00 | Coldingham | Summer | 1-2 Years |
| S2-519 | Claire | Fri | 10:45 | Lothianburn | Autumn | 3-4 Years |
| B3-435 | Jose | Wed | 09:30 | Gorebridge | Spring | Babies |
| ... | ... | ... | ... | ... | ... | ... |

(i) Claire is no longer able to run the 3-4 Years class on a Tuesday in the Autumn block.

The SQL statement below is written to make the change.

```
DELETE FROM Class
WHERE leaderName = "Claire"
AND classAge = "3-4 Years";
```

Give one reason why this SQL statement is not fit for purpose. **1**

(ii) The Gorebridge classes are no longer running.

Write the SQL statement to remove all the Gorebridge classes. **2**

**[END OF SECTION 2]**

MARKS | DO NOT WRITE IN THIS MARGIN

## SECTION 3 — WEBSITE DESIGN AND DEVELOPMENT — 25 marks

**Attempt ALL questions**

**16.**

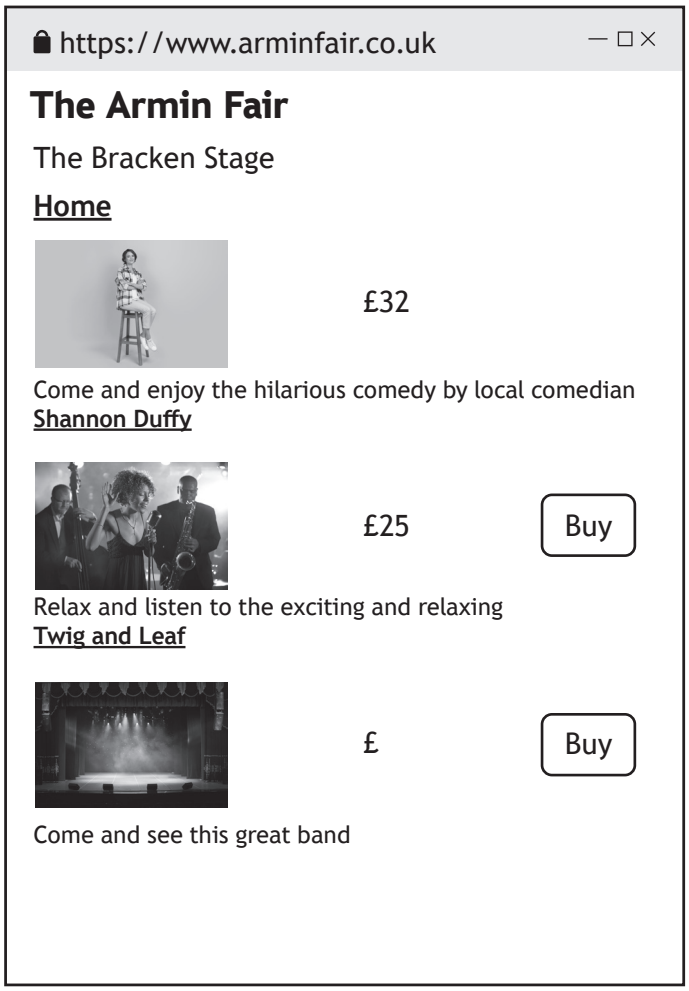

The Armin Fair website allows customers to buy tickets for shows taking place during the fair.

The web page for the Bracken Stage is shown below.

(a) State two reasons why the above web page is not fit for purpose. **2**

Reason 1 _____

_____

Reason 2 _____

_____

**[Turn over**

MARKS | DO NOT WRITE IN THIS MARGIN

**16. (continued)**

(b) The web page contains internal hyperlinks.

Describe what is meant by an internal hyperlink. **1**

**17.** A website has been created to help users play video games. The website makes use of animated images.

(a) State a suitable standard file format for these animated images. **1**

(b) The animated images were taken from another website.

Describe how the Copyright, Designs and Patents Act protects the rights of the original creator of the images. **1**

**18.** Describe one benefit of using an external CSS file. **1**

MARKS | DO NOT WRITE IN THIS MARGIN

**19.** The Vulpes fox charity would like a website to increase public knowledge of foxes.

(a) The following content is required.

> The website will have pages about different types of foxes where users can view pictures and listen to the sounds made by each fox. The charity logo needs to be visible at the top of each page.

Identify a functional requirement of the above website. **1**

_____

_____

(b)

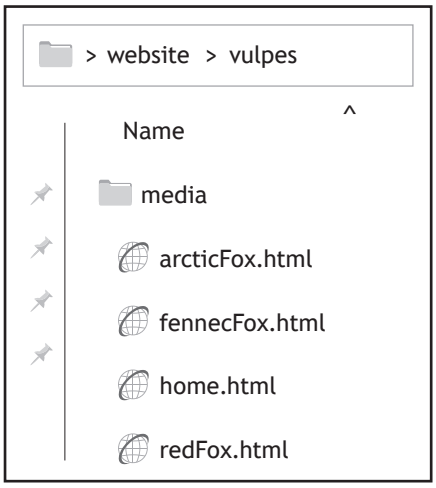

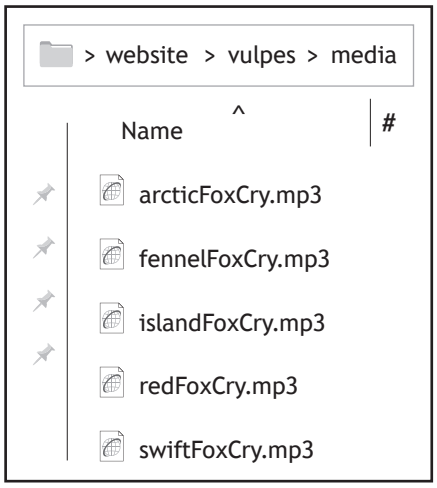

All the sounds used on the website are stored in a folder called 'media' in the following locations.

(i) Using this structure, complete the following code to play the sound 'redFoxCry.mp3' when the play button is pressed on the redFox web page. **3**

```
<___________ controls>

<source src = "_____________________________________"

type= "audio/mpeg" >

</___________ >
```

**[Turn over**

MARKS | DO NOT WRITE IN THIS MARGIN

**19. (b) (continued)**

(ii) Upon testing, the fox sounds were found to take too long to download.

Describe how the file size can be reduced without altering the length of the sound. **1**

_____

_____

(c) When the cursor moves over an image of the fox it changes the picture from one of a fox in a sitting down position to one of the fox lying down.

Identify the language and the event used to implement this. **2**

Language _____

Event _____

(d) Part of the HTML and CSS for the 'Contact us' page for the Vulpes website is shown below.

contactUs.html

```
<html>
<head>
<link rel="stylesheet" type="text/css"
href="Styles.css">
</head>
<body>
<img src="logo.png">
<a href="home.html">Back to home page</a>
<div id="titleSection">
<h1 style="text-align:center">Vulpes</h1>
<p>Contact us</p>
</div>
<div>
<p>We're here to help, whether to answer
a fox question or assist you to find more
information about foxes. Contact us using
one of the methods below</p>
</div>
<div>
<h1>Methods</h1>
<ol>
<li>Phone Number - 07700900833</li>
<li>Email - info@vulpes.uk</li>
<li>Address - Currently our offices are
closed</li>
</ol>
</div>
…
```

Styles.css

```
body{background-color:violet;}

#titleSection{text-align: right;
background-color:yellow;
}

div{text-align:left;}

h1{text-align:right; }
```

*X816750128*

MARKS | DO NOT WRITE IN THIS MARGIN

**19.**

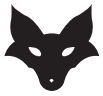

**(d) (continued)**

Draw how the web page will look when viewed in a browser. Some of the content has already been added. **3**

Back to home page

We're here to help, whether to answer a fox question or assist you to find more information about foxes. Contact us using one of the methods below.

1. Phone Number - 07700900833
2. Email - info@vulpes.uk
3. Address - Currently our offices are closed

**[Turn over**

MARKS | DO NOT WRITE IN THIS MARGIN

**20.**

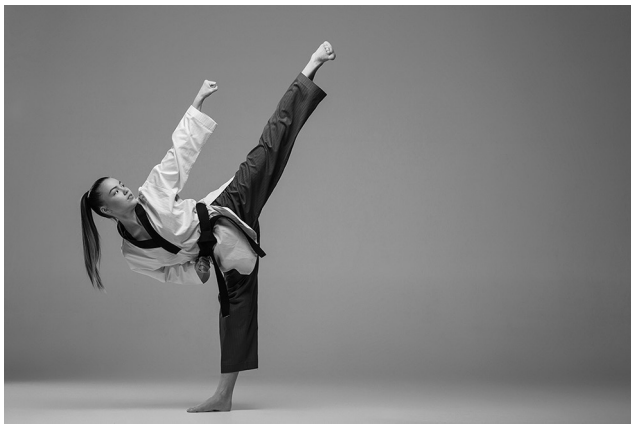

The Shotokan Karate Club wants to create a website so members can view techniques and find information about the club.

(a)

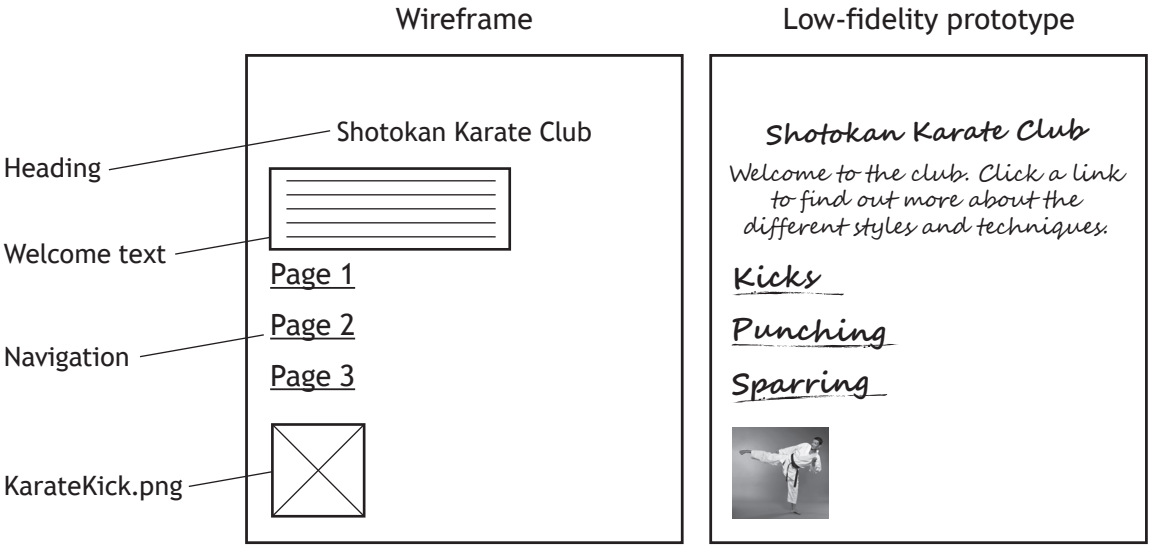

During website design both a wireframe and a low-fidelity prototype are created.

Explain why wireframes and low-fidelity prototypes are used when designing a website. **2**

Wireframe _____

_____

_____

Low-fidelity prototype _____

_____

_____

*X816750130*

**20. (continued)**

MARKS | DO NOT WRITE IN THIS MARGIN

(b) Four pages for the website are shown below.

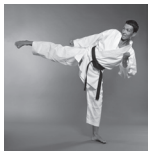

https://www.shotokanclub.co.uk

Shotokan

**Shotokan Karate Club**

Welcome to the club. Click a link to find out more about the different styles and techniques

**Kicks**

**Punches**

**Sparring**

https://www.shotokanclub.co.uk/kicks

Shotokan

back to home page

**Kicks**

This page is about all the different types of kicks being taught at the Shotokan Club. Learn them all and become a master!

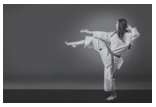

**Foot sweep**

This kick is used to trip an opponent. Click the link to go to the Karate Association for a demo

**Foot sweep demo**

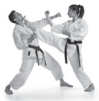

https://www.shotokanclub.co.uk/sparring

Shotokan

back to home page

**Sparring**

**What is sparring?**

Sparring is karate in action! This allows you to put all your techniques in use within a spontaneous situation.

**Skill development**

Sparring builds mobility, control and distance. It is also used to build endurance.

https://www.shotokanclub.co.uk/punches

Shotokan

back to home page

**Punches**

**Snap punch**

This can be described as a punch that instantly connects to the target and returns immediately.

**Lunge punch**

This punch involves taking a step. It is the most powerful punch in karate.

**Hook punch**

This punch starts at your hip and moves towards the opponent's temple.

Draw the navigational structure for this website. **4**

**20. (continued)**

MARKS | DO NOT WRITE IN THIS MARGIN

(c) Part of the code from the 'Punches' page is shown below.

punches.html

```
…
<body>
<h1>Shotokan</h1>
<a href="shotokanclub.co.
uk">back to home page</a>
<h2>Punches</h2>

<div>
<h3>Snap punch</h3>
<p>This can be described as a
punch that instantly connects
to the target and returns
immediately.<p>
</div>

<div>
<h3>Lunge punch</h3>
<p>This punch involves taking
a step. It is the most
powerful punch in karate.</p>
</div>

<div>
<h3>Hook punch</h3>
<p>This punch starts at your
hip and moves towards the
opponent's temple.</p>
…
```

styles.css

```
body{ background-color :
lightBlue;
}

h2{ font-family: Arial;
font-size : 24px;
text-align: center;
}

h3{font-family: Arial;
color: yellow;
}
```

The club have decided to make the lunge punch their training focus. To show this they want the heading below to be red.

```
<h3>Lunge punch</h3>
```

Write an external CSS class to style the text and edit the HTML above to implement this change. **3**

CSS rule

Edited HTML

**[END OF SECTION 3]**

**[END OF QUESTION PAPER]**

MARKS | DO NOT WRITE IN THIS MARGIN

## ADDITIONAL SPACE FOR ANSWERS

*X816750133*

MARKS | DO NOT WRITE IN THIS MARGIN

## ADDITIONAL SPACE FOR ANSWERS

*X816750134*

[BLANK PAGE]

DO NOT WRITE ON THIS PAGE

*X 8 1 6 7 5 0 1 3 5*

**[BLANK PAGE]**

**DO NOT WRITE ON THIS PAGE**

*Acknowledgement of copyright*

| | |
|---|---|
| Question 4 | smspsy/shutterstock.com |
| Question 16 | Roman Samborskyi/shutterstock.com |
| | sirtravelalot/shutterstock.com |
| | Kozlik/shutterstock.com |
| Question 20 | Master1305/shutterstock.com |
| Question 20 (a) | ingret/shutterstock.com |
| Question 20 (b) | cirkoglu/shutterstock.com |
| | Kruglov_Orda/ shutterstock.com |


*X816750136*